2023 Day 4

#PuzzleAdventCalendar

Created by David Millar (;)
(dave@davegoesthedistance.com)
https://thegriddle.net · @thegriddle@puz.fun

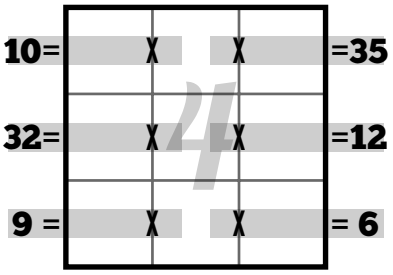

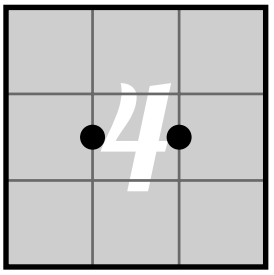

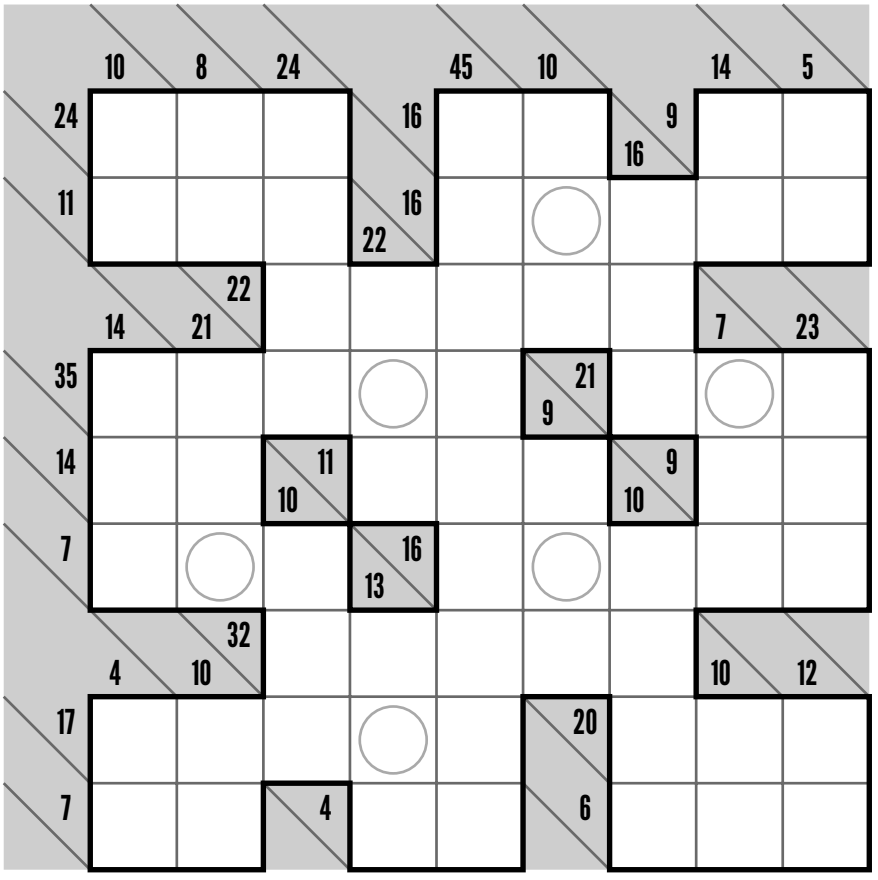

Place the numbers 1 through 9 into the 3x3 block while making sure that the multiplication problems are correct.

Neighboring cells sharing a shaded dot must share a 2:1 relationship.

Today's feature puzzle is Kakuro. Place digits from 1 to 9 into each grid cell to form the sums provided. No row or column segment may repeat a digit.